**ECE-320, Practice Quiz #1**

Problems 1 and 2 refer to the following transfer function $H(s) = \dfrac{2s+1}{(s+1)^2+4}$

**1)** For this transfer function, the corresponding impulse response $h(t)$ is composed of which terms?

a) $e^{-t}\cos(2t), e^{-t}\sin(2t)$ b) $e^{-2t}\cos(t), e^{-2t}\sin(t)$

c) $e^{-t}\cos(4t), e^{-t}\sin(4t)$ d) $e^{-4t}\cos(t), e^{-4t}\sin(t)$

**2)** The **poles** of the transfer function are

a) $2 \pm j$ b) $-2 \pm j$

c) $-1 \pm 2j$ d) $-1 \pm 4j$

Problems 3 and 4 refer to the impulse responses of six different systems given below:

$$h_1(t) = [1+e^{-t}]u(t)$$
$$h_2(t) = e^{-2t}u(t)$$
$$h_3(t) = [2+\sin(t)]u(t)$$
$$h_4(t) = [1-t^3e^{-0.1t}]u(t)$$
$$h_5(t) = [1+t+e^{-t}]u(t)$$
$$h_6(t) = [te^{-t}\cos(5t)+e^{-2t}\sin(3t)]u(t)$$

**3)** The number of (asymptotically) **maginally stable systems** is a) 0 b) 1 c) 2 d) 3

**4)** The number of (asymptotically) **unstable systems** is a) 0 b) 1 c) 2 d) 3

**5)** Which of the following transfer functions represents a (asymptotically) **stable** system?

$$G_a(s)=\frac{s-1}{s+1} \qquad G_b(s)=\frac{1}{s(s+1)} \qquad G_c(s)=\frac{s}{s^2-1}$$

$$G_d(s)=\frac{s+1}{(s+1+j)(s+1-j)} \qquad G_e(s)=\frac{(s-1-j)(s-1+j)}{s} \qquad G_f(s)=\frac{(s-1-j)(s-1+j)}{(s+1-j)(s+1+j)}$$

a) all but $G_c$ b) only $G_a$, $G_b$, and $G_d$ c) only $G_a$, $G_d$, and $G_f$

d) only $G_d$ and $G_f$ e) only $G_a$ and $G_d$

Problems 6 and 7 refer to the following impulse responses of six different systems

$$h_1(t)=[te^{-t}]u(t)$$
$$h_2(t)=e^{-2t}u(t)$$
$$h_3(t)=[2e^{-2t}+t^3\sin(t)]u(t)$$
$$h_4(t)=[1-t^3e^{-0.1t}]u(t)$$
$$h_5(t)=[1+t+e^{-t}]u(t)$$
$$h_6(t)=[te^{-t}\cos(5t)+e^{-2t}\sin(3t)]u(t)$$

**6)** The number of (asymptitcally) **<u>unstable</u>** systems is a) 1 b) 2 c) 3 d) 4

**7)** The number of (asymptotically) **<u>marginally stable</u>** systems is a) 1 b) 2 c) 3 d) 4

**8)** Which of the following transfer functions represents a (asymptotically) **stable** system?

$$G_a(s)=\frac{s-1}{s+1} \qquad G_b(s)=\frac{s}{(s+1)} \qquad G_c(s)=\frac{s}{s^2-1}$$

$$G_d(s)=\frac{s+1}{(s+1+j)(s+1-j)} \qquad G_e(s)=\frac{(s-1-j)(s-1+j)}{(s+2)^2} \qquad G_f(s)=\frac{(s-1-j)(s-1+j)}{(s+1-j)(s+1+j)}$$

a) all but $G_c$ b) only $G_a$, $G_b$, and $G_d$ c) only $G_a$, $G_d$, and $G_f$ d) only $G_d$ and $G_f$

e) only $G_a$ and $G_d$

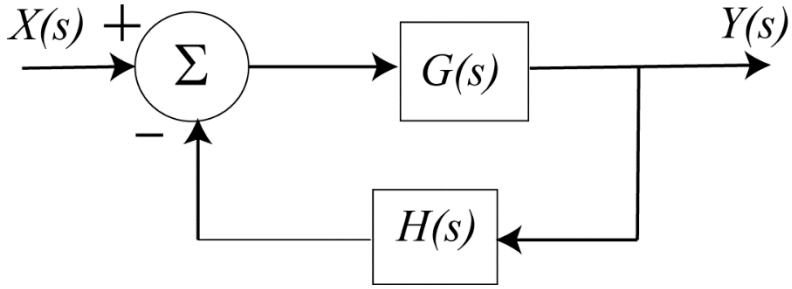

For problems 9-13, consider the signal flow graph representation of the following block diagram.

**9)** The **path** is a) 1 b) $G$ c) $H$ d) $GH$ e) none of these

**10)** The **loop** is a) 1 b) $G$ c) H d) GH e) none of these

**11)** The **determinant** ($\Delta$) is a) 1 b) 1-$GH$ c) 1+$GH$ d) none of these

**12)** The **cofactor** is a) 1 b) $G$ c) $H$ d) $GH$ e) none of these

**13)** The **transfer function** is a) 1 b) G c) GH d) $\frac{G}{1-GH}$ e) $\frac{G}{1+GH}$

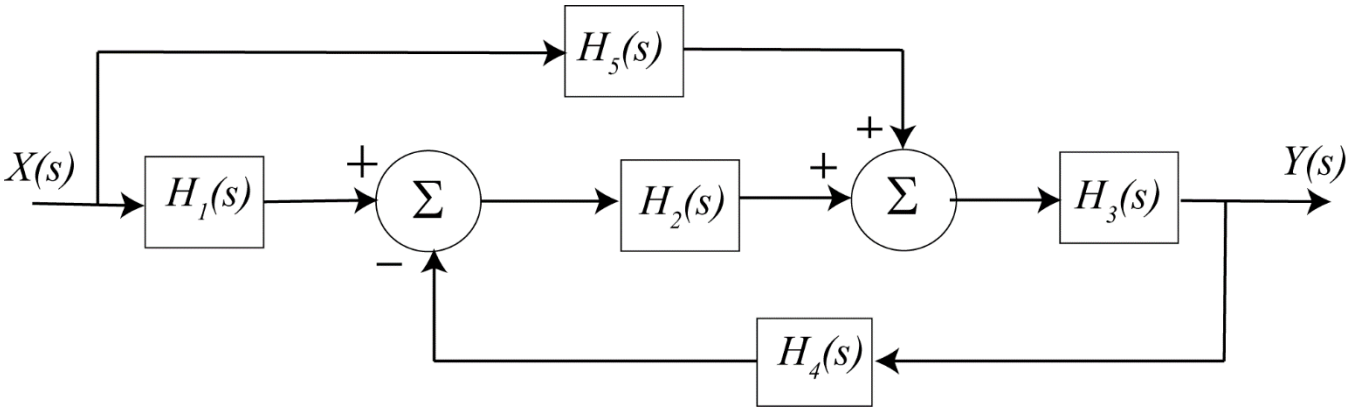

For problems 14-17, consider the signal flow graph representation of the following block diagram.

**14)** How many **paths** are there? a) 0 b) 1 c) 2 d) 3 e) 4

**15)** How many **loops** are there? a) 0 b) 1 c) 2 d) 3 e) 4

**16)** The **determinant** ($\Delta$) is a) 1 b) $1-H_2H_3H_4$ c) $1+H_2H_3H_4$ d) none of these

**17)** The **transfer function** is a) 1 b) $\frac{H_3H_5+H_1H_2H_3}{1+H_2H_3H_4}$ c) $\frac{H_3H_5+H_1H_2H_3}{1-H_2H_3H_4}$

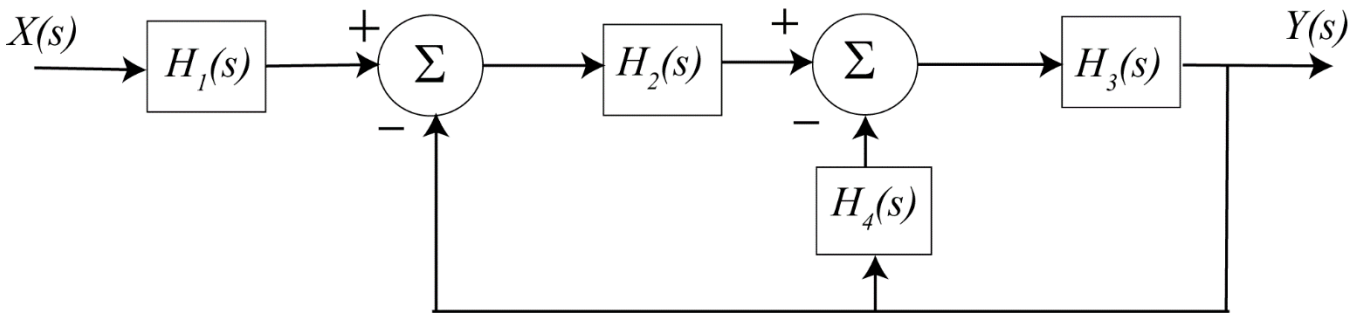

For problems 18 – 21 consider the signal flow graph representation of the following block diagram.

**18)** How many **paths** are there? a) 0 b) 1 c) 2 d) 3 e) 4

**19)** How many **loops** are there? a) 0 b) 1 c) 2 d) 3 e) 4

**20)** The **determinant** ($\Delta$) is a) 1 b) $1-H_2H_3-H_3H_4$ c) $1+H_2H_3+H_3H_4$ d) none of these

**21)** The **transfer function** is a) 1 b) $\dfrac{H_1H_2H_3}{1-H_2H_3-H_3H_4}$ c) $\dfrac{H_1H_2H_3}{1+H_2H_3+H_3H_4}$

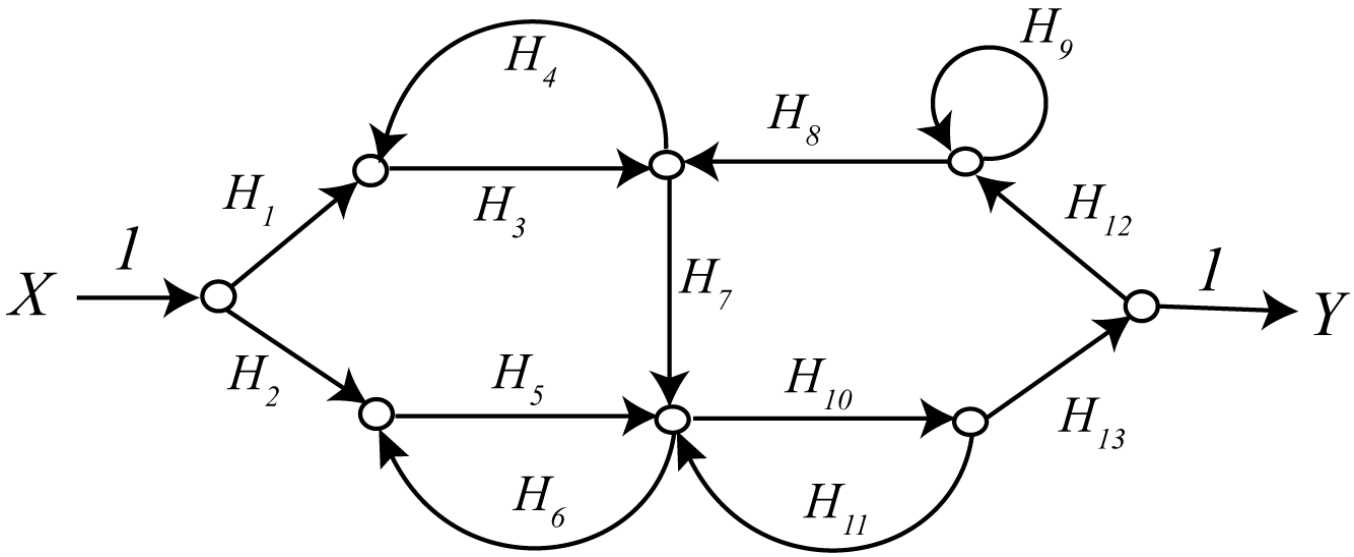

For problems 22-24 consider the following signal flow graph

**22)** How many **paths** are there? a) 1 b) 2 c) 3 d) 4

**23)** How many **loops** are there? a) 2 b) 3 c) 4 d) 5 e) 6 f) 7

**24)** Are any of the **cofactors** equal to 1? a) yes b) no

*Answers: 1-a, 2-c, 3-d, 4-b, 5-c, 6-b, 7-a, 8-a, , 9-b, 10-e, 11-c, 12-a, 13-e, 14-c, 15-b, 16-c, 17-b, 18-b, 19-c, 20-c, 21-c, 22-b, 23-d, 24-b*