Name _____ Mailbox _____

# ECE-320 Quiz #4

For problems 1-3 , consider a closed loop system with transfer function

$$G_0(s) = \frac{s+a}{s^2+bs+k}$$

**1)** The sensitivity to variations in $k$, $S_k^{G_0}(s)$, is

a) $\frac{k}{s^2+bs+k}$ b) $\frac{-k}{s^2+bs+k}$ c) 1 d) $\frac{k}{s+a} - \frac{k}{s^2+bs+k}$ e) none of these

**2)** The sensitivity to variations in $b$, $S_b^{G_0}(s)$, is

a) $\frac{-b}{s^2+bs+k}$ b) $\frac{-bs}{s^2+bs+k}$ c) 1 d) $\frac{b}{s+a} - \frac{bs}{s^2+bs+k}$ e) none of thes

**3)** The sensitivity to variations in $a$, $S_a^{G_0}(s)$, is

a) $\frac{a}{s^2+bs+k}$ b) $\frac{-a}{s^2+bs+k}$ c) 1) d) $\frac{a}{s+a}$ e) none of these

**4)** Assume we compute the sensitivity of a system with nominal value $a = 4$ to be

$$S_a^{G_0}(s) = \frac{1}{s+a}$$

For what frequencies will the sensitivity function be less than $\frac{1}{\sqrt{32}}$ ?

a) $\omega < 4$ rad / sec b) $\omega > 4$ rad / sec c) $\omega > 16$ rad / sec d) $\omega < 16$ rad / sec e) none of these

Name _____ Mailbox _____

**5)** Assume we compute the sensitivity of a system with nominal value $a = 3$

to be

$$S_a^{G_0}(s) = \frac{s+2}{s+1+a}$$

For what frequencies will the sensitivity function be greater than $\sqrt{\frac{10}{16}}$ ?

a) $\omega < 4$ rad / sec b) $\omega > 4$ rad / sec c) $\omega > 16$ rad / sec d) $\omega < 16$ rad / sec e) none of these

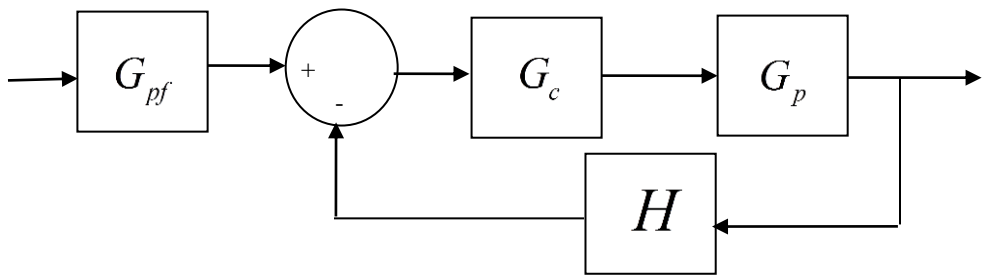

Problems 6-9 refer to the following system

**6)** To reduce the sensitivity of the closed loop transfer function variations in the plant $G_p$ , we should

a) make $|G_c(j\omega)G_p(j\omega)H(j\omega)|$ large b) make $|G_c(j\omega)G_p(j\omega)H(j\omega)|$ small

c) make $G_{pf}$ large d) do nothing, we cannot change the sensitivity

**7)** To reduce the sensitivity of the closed loop transfer function to variations in the prefilter $G_{pf}$ , we should

a) make $|G_c(j\omega)G_p(j\omega)H(j\omega)|$ large b) make $|G_c(j\omega)G_p(j\omega)H(j\omega)|$ small

c) make $G_{pf}$ small d) do nothing, we cannot change the sensitivity

**8)** To reduce the sensitivity of the closed loop transfer function to variations in the controller $G_c$ we should

a) make $|G_c(j\omega)G_p(j\omega)H(j\omega)|$ large b) make $|G_c(j\omega)G_p(j\omega)H(j\omega)|$ small

c) make $|H(j\omega)|$ large d) do nothing, we cannot change the sensitivity

Name _____ Mailbox _____

**9)** To reduce the sensitivity of the closed loop transfer function to variations in the sensor $H$ , we should

a) make $|G_c(j\omega)G_p(j\omega)H(j\omega)|$ large b) make $|G_c(j\omega)G_p(j\omega)H(j\omega)|$ small

c) make $G_{pf}$ large d) do nothing, we cannot change the sensitivity

**10)**

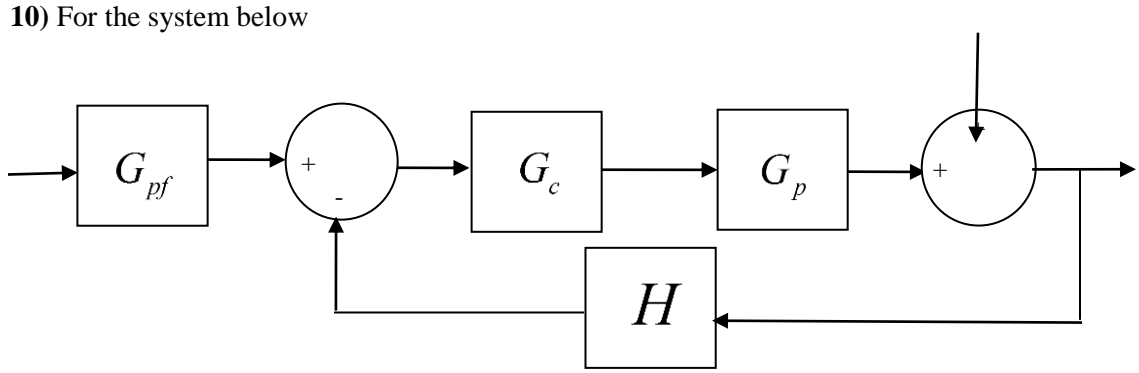

For the system below

to reduce the effects of the external disturbance $D$ on the system output, we should

a) make $|G_c(j\omega)G_p(j\omega)H(j\omega)|$ large b) make $|G_c(j\omega)G_p(j\omega)H(j\omega)|$ small

c) make $G_{pf}$ large d) do nothing, we cannot change the sensitivity

**11)**

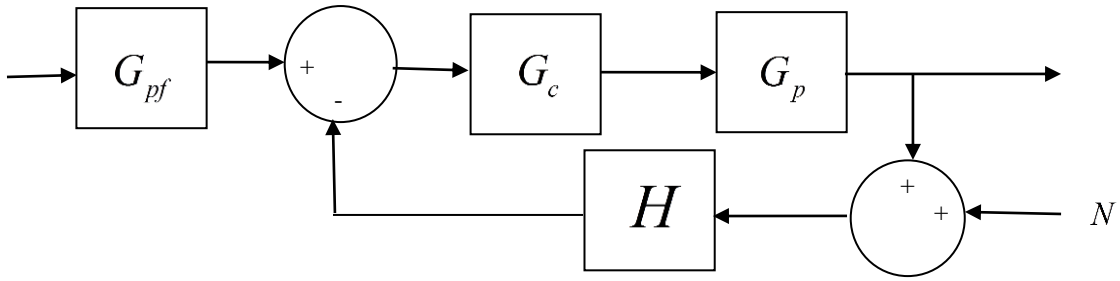

For the system below

to reduce the effects of sensor noise $N$ on the closed loop system , we should

a) make $|G_c(j\omega)G_p(j\omega)H(j\omega)|$ large b) make $|G_c(j\omega)G_p(j\omega)H(j\omega)|$ small

c) make $|H(j\omega)|$ large d) do nothing, we cannot change the sensitivity